1300 Henley Court
Pullman, WA 99163
509.334.6306
www.store.digilent.com

Real Analog Chapter 12: Steady-state Sinusoidal Power

Revised May 15, 2017

12 Introduction and Chapter Objectives

In this chapter we will address the issue of power transmission via sinusoidal (or AC) signals. This topic is extremely important, since the vast majority of power transmission in the world is performed using AC voltages and currents.

For the most part, the topic of AC power transmission focuses on the average power delivered to a load over time. In general, it is not productive to focus on the power transmission at a particular time since, if the load contains energy storage elements (such as capacitors and inductors), it is possible that at times the load will absorb power and at other times the load will release power. This characteristic leads to the concepts of *average power* and *reactive power* – average power is typically the power that is converted by the load to useful work, while reactive power is the power that is simply exchanged by energy storage elements. Power companies cannot really charge customers for power which is not absorbed by the load, so one primary goal in AC power transmission is to reduce the reactive power that is sent to the load.

In this chapter we introduce the basic topics relative to calculation of AC power. In section 12.1, we introduce the basic concepts associated with AC power, including the notion that a load containing energy storage elements may alternately absorb and release power. This discussion will lead to the concepts of average power and reactive power, which are discussed in section 12.2. Power calculations are often presented in terms of RMS values; these are introduced in section12.3. The relative roles of average and reactive power are often characterized by the apparent power and the power factor, which are presented in section 12.4. In section 12.5, we will use complex numbers to simultaneously quantify the average power, the reactive power, the apparent power, and the power factor. Finally, in section 12.6, we examine approaches to reduce the reactive power which is exchanged between the power company and the user. This technique is called power factor correction.

After completing this chapter, you should be able to:

- Define instantaneous power, average power, and reactive power
- Define real power, reactive power, and complex power
- Define RMS signal values and calculate the RMS value of a given sinusoidal signal
- State, from memory, the definition of power factor and calculate the power factor from a given combination of voltage and current sinusoids
- Draw a power triangle
- Correct the power factor of an inductive load to a desired value

Copyright Digilent, Inc. All rights reserved.
Other product and company names mentioned may be trademarks of their respective owners.

12.1 Instantaneous Power

We will begin our study of steady-state sinusoidal power by examining the power delivered by a sinusoidal signal as a function of time. We will see that, since all the signals involved are sinusoidal, the delivered power varies sinusoidally with time. This time-varying power is called instantaneous power, since it describes the power delivered to the load at every instant in time. The instantaneous power will not, in general, be directly useful to us in later sections but it does provide the basis for understanding the concepts presented throughout this chapter.

In chapter 1, we saw that power is the product of voltage and current, so that power as a function of time is:

$$p(t) = v(t) \cdot i(t) \qquad \text{Eq. 12.1}$$

Power as a function of time is often called *instantaneous power*, since it provides the power at any instant in time. So far, this is the only type of power with which we have been concerned. If our voltages and currents are sinusoidal, as is the case for AC power, we can write *v(t)* and *i(t)* as:

$$v(t) = V_m \cos(\omega t + \theta_v) \qquad \text{Eq. 12.2}$$

And:

$$i(t) = I_m \cos(\omega t + \theta_i) \qquad \text{Eq. 12.3}$$

Where, of course, V_m and θ_v are the amplitude and phase angle of the voltage signal while I_m and θ_i are the amplitude and phase angle of the current signal. It should be noted at this point that the voltage and current signals of equations (12.2) and (12.3) are <u>not</u> independent of one another. Figure 12.1 shows the overall system being analyzed – the voltage *v(t)* and the current *i(t)* are the voltage and current applied to some load. If the load has some impedance, Z_L, the voltage and current are related through this impedance. Thus, if we represent v(t) and i(t) in phasor form as p(t)=v(t) and $i(t) = \underline{I}e^{j\omega t}$, then $\underline{V} = Z_L \cdot \underline{I}$.

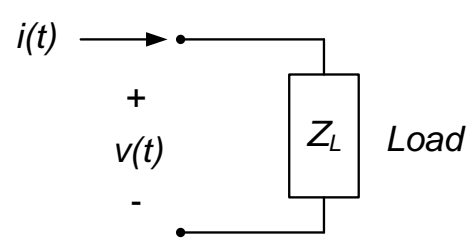

Figure 12.1. Voltage and current applied to a load.

Substituting equations (12.2) and (12.3) into equation (12.1) results in:

$$p(t) = V_m I_m \cos(\omega t + \theta_v)\cos(\omega t + \theta_i) \qquad \text{Eq. 12.4}$$

Equation (12.4) can be re-written, using some algebra and trigonometric identities, as:

$$p(t) = \frac{V_m I_m}{2}\{\cos(\theta_v - \theta_i) + \cos(2\omega t + \theta_v + \theta_i)\} \qquad \text{Eq. 12.5}$$

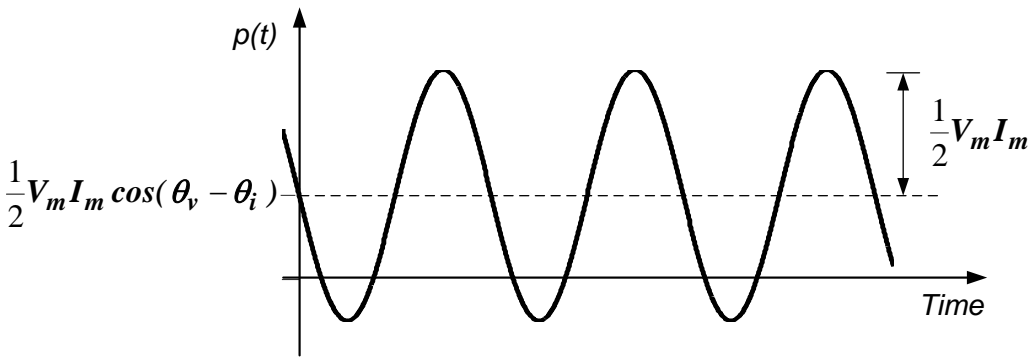

Figure 12.2. Plot of instantaneous power vs. time.

Since V_m, θ_v, I_m, and θ_i are all constants, we can see that equation (12.5) is the sum of two terms: a constant value, $\frac{V_m I_m}{2}\cos(\theta_v - \theta_i)$, and a sinusoidal component, $\frac{V_m I_m}{2}\cos(2\omega t + \theta_v + \theta_i)$. The time-domain relationship of equation (12.5) is plotted in Fig. 12.2. The signal's average value is $\frac{V_m I_m}{2}\cos(\theta_v - \theta_i)$ and has a sinusoidal component with an amplitude of $\frac{V_m I_m}{2}$.

Copyright Digilent, Inc. All rights reserved.
Other product and company names mentioned may be trademarks of their respective owners.

Section Summary:

- The power delivered to a load by a sinusoidal (or AC) signal has two components: an average value and a sinusoidal component.
- Both the average value and the sinusoidal component are dependent upon the amplitude and phase angles of the voltage and current delivered to the load. These values are, in turn, set by the impedance of the load.
- The average power is dissipated or absorbed by the load. This power is electrical power which is converted to heat or useful work.
- The sinusoidal component of the power is due to energy storage elements in in the load; this power is exchanged (in some sense) between the load and the system supplying power. It is purely electrical energy which the load is not using to perform useful work.

12.1 Exercises

1. The current and voltage delivered to a load are i(t) = 2cos(100t) and v(t) = 120cos(100t+65°), respectively. Calculate the average power delivered to the load and the amplitude of the sinusoidal component of the power.

12.2 Average and Reactive Power

Examination of equation (12.5) and Fig. 12.2 indicates that the instantaneous power can be <u>either</u> positive or negative, so the load is alternately absorbing or releasing power. The overall amount of power absorbed vs. power released is dependent primarily upon the $\cos(\theta_v - \theta_i)$ term. If the voltage and current are in phase, $\theta_v - \theta_i$, $\cos(\theta_v - \theta_i) = 1$ and the instantaneous power is <u>never</u> negative. The voltage and current have the same phase if the load is purely resistive – a resistor <u>always</u> absorbs power. If the voltage and current are 90° out of phase, as is the case for a purely capacitive or purely inductive load, $\cos(\theta_v - \theta_i) = 0$. In this case, the instantaneous power curve is a pure sinusoid with no DC offset, so <u>on average</u> no power is delivered to the load. This is consistent with our models of capacitors and inductors as energy storage elements, which do not dissipate any energy.

The concepts presented in the paragraph above can be mathematically presented by rearranging equation (12.5) yet again. Application of additional trigonometric identities and performing more algebra results in:

$$p(t) = \frac{V_m I_m}{2}\cos(\theta_v - \theta_i)\,[1 + \cos(2\omega t)] + \frac{V_m I_m}{2}\sin(\theta_v - \theta_i)\,[\sin(2\omega t)] \qquad \text{Eq. 12.6}$$

Copyright Digilent, Inc. All rights reserved.
Other product and company names mentioned may be trademarks of their respective owners.

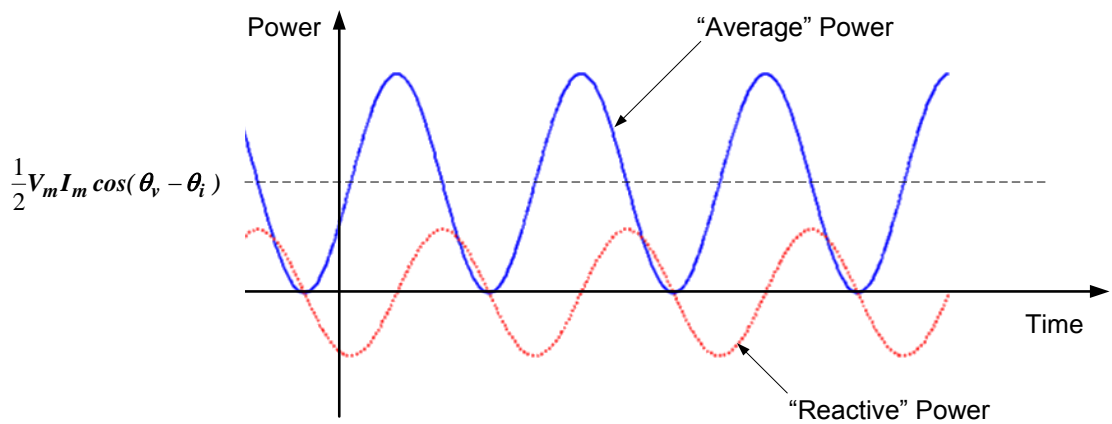

Figure 12.3. Components of instantaneous power vs. time.

The two terms in equation (12.6) are plotted separately in Fig. 12.3. The first term, $\frac{V_m I_m}{2}\cos(\theta_v - \theta_i)\,[1 + \cos(2\omega t)]$, has an average value of $\frac{V_m I_m}{2}\cos(\theta_v - \theta_i)$, while the second term, $\frac{V_m I_m}{2}\sin(\theta_v - \theta_i)[\sin(2\omega t)]$, has an average value of zero. Thus, the average power delivered to a load is:

$$P = \frac{V_m I_m}{2}\cos(\theta_v - \theta_i) \qquad \text{Eq. 12.7}$$

The amplitude of the term $\frac{V_m I_m}{2}\sin(\theta_v - \theta_i)[\sin(2\omega t)]$, which provides no average power to the load, is termed the *reactive* power, Q:

$$Q = \frac{V_m I_m}{2}\sin(\theta_v - \theta_i) \qquad \text{Eq. 12.8}$$

The reactive power is a measure of the amount of power which is delivered to the load, but is not absorbed by the load – the load returns this power to the source!

Section Summary:

- The *average* power delivered to a load is:

$$P = \frac{V_m I_m}{2}\cos(\theta_v - \theta_i)$$

  where V_m and θ_v are the amplitude and phase angle of the voltage while I_m and θ_i are the amplitude and phase angle of the current. The average power is often also called the *real* power. The average power is also the power dissipated by any resistive elements in the load. Units of average power are Watts (abbreviated W).

- The *reactive* power delivered to a load is:

$$Q = \frac{V_m I_m}{2}\sin(\theta_v - \theta_i)$$

  The reactive power is not actually absorbed by the load; it is stored by the energy storage elements in the load and then returned to the source. The units of reactive power are taken to be Volt-Amperes Reactive (abbreviated VAR). Note that technically watts are the same as volt-amps, but we have changed terminology to avoid any confusion between real and reactive power.

Copyright Digilent, Inc. All rights reserved.
Other product and company names mentioned may be trademarks of their respective owners.

12.2 Exercises:

1. The current and voltage delivered to a load are i(t) = 2cos(100t) and v(t) = 120cos(100t+65°), respectively. Calculate the average power delivered to the load and the reactive power delivered to the load.

12.3 RMS Values

In sections 12.1 and 12.2, we introduced some basic quantities relative to delivery of power using sinusoidal signals. We saw that power dissipated by a load (essentially, any energy which is converted to non-electrical energy such as heat or work) is the *average power*. *Reactive power* results from energy which is stored by capacitors and inductors in the load and is then returned to the source without dissipation.

In this chapter, we continue our study of AC power analysis. We will introduce the concept of the root-mean-square (RMS) value of a signal as a way to represent the power of a time-varying signal. We will also introduce *complex power* as a way to conveniently represent both average and reactive power as a single complex number. We also introduce power factor as a way to represent the efficiency of the transfer of power to a load.

It is often desirable to compare different types of time-varying signals (for example, square waves vs. triangular waves vs. sinusoidal waves) using a very simple metric. Different types of signals are often compared by their RMS (root-mean-squared) values. The general idea behind the RMS value of a time-varying signal is that we wish to determine a constant value, which delivers the same average power to a resistive load.

The average value, *P*, of an instantaneous power *p(t)* is defined to be:

$$P = \frac{1}{T}\int_{t\_0}^{t_0+T} p(t)dt \qquad \text{Eq. 12.9}$$

The power delivered to a resistive load by a constant voltage or current source is, from chapter 1.1,

$$P = R \cdot I_{eff}^2 = \frac{v_{eff}^2}{R} \qquad \text{Eq. 12.10}$$

I_{eff} and V_{eff} are the effective (or constant) current and voltage, respectively, applied to the resistive load, *R*. It is our goal to equate equations (12.9) and (12.10) to determine the effective voltage or current values, which deliver the same average power to a resistive load as some time-varying waveform.

Assuming that a current is applied to a resistive load, the instantaneous power is $p(t) = R \cdot i^2(t)$. Substituting this into equation (12.9) and equating to equation (12.10) results in:

$$R \cdot I_{eff}^2 = \frac{1}{T}\int_{t_0}^{t_0+T} R \cdot i^2(t)dt \qquad \text{Eq. 12.11}$$

Solving this for I_{eff} results in:

$$I_{eff} = I_{RMS} = \sqrt{\frac{1}{T}\int_{t_0}^{t_0+T} i^2(t)dt} \qquad \text{Eq. 12.12}$$

And the effective current is the square root of the mean of the square of the time-varying current. This is also called the RMS (or root-mean-square) value, for rather obvious reasons.

A similar process can be applied to the voltage across a resistive load, so that $p(t) = \frac{v^2(t)}{R}$. Equating this epression to equation (12.9) results in:

Copyright Digilent, Inc. All rights reserved.
Other product and company names mentioned may be trademarks of their respective owners.

$$V_{eff} = V_{RMS} = \sqrt{\frac{1}{T}\int_{t_0}^{t_0+T} v^2(t)dt} \qquad \text{Eq. 12.13}$$

So that the definition of an RMS voltage is equivalent to the definition of an RMS current.

Equations (12.12) and (12.13) are applicable to any time-varying waveform; the waveforms of interest to us are sinusoids, with zero average values (per equations (12.10) and (12.11)). In this particular case, the RMS values can be calculated to be:

$$V_{eff} = V_{RMS} = \frac{V_m}{\sqrt{2}} \qquad \text{Eq. 12.14}$$

And

$$I_{eff} = I_{RMS} = \frac{I_m}{\sqrt{2}} \qquad \text{Eq. 12.15}$$

Where V_m and I_m are the peak (or maximum) values of the voltage and current waveforms, per equations (12.10) and (12.11). Please note that equations (12.14) and (12.15) are applicable only to sinusoidal signals with zero average values.

The average and reactive powers given by equations (12.16) and (12.17) can be written in terms of the RMS values of voltage and current as follows:

$$P = V_{RMS}I_{RMS}\cos(\theta_v - \theta_i) \qquad \text{Eq. 12.16}$$

And

$$Q = V_{RMS}I_{RMS}\sin(\theta_v - \theta_i) \qquad \text{Eq. 12.17}$$

Section Summary:

- The RMS value of a sinusoidal signal $f(t) = F_m\cos(\omega t + \theta)$ is given by:

$$f_{RMS} = \frac{F_m}{\sqrt{2}}$$

- The above formula cannot be used for any signal other than a pure sinusoid with no offset.

12.3 Exercises

1. The current and voltage delivered to a load are $i(t) = 2\cos(100t)$ And $v(t) = 120\cos(100t + 65°)$, e=respectively. What are the RMS values of voltage and current?

12.4 Apparent Power and Power Factor

In the previous subsections, we have seen that average power can be represented in terms of either the magnitudes of the voltage and current or the RMS values of the voltage and current and a multiplicative factor consisting of the cosine of the difference between the voltage phase and the current phase:

$$P = \frac{V_m I_m}{2}\cos(\theta_v - \theta_i) = V_{RMS}I_{RMS}\cos(\theta_v - \theta_i)$$

It is sometimes convenient to think of the average power as being the product of *apparent power* and a *power factor* (abbreviated *pf*). These are defined below:

Copyright Digilent, Inc. All rights reserved.
Other product and company names mentioned may be trademarks of their respective owners.

- The apparent power is defined as either $\frac{V_m I_m}{2}$ or $V_{RMS} I_{RMS}$. (the two terms are, of course, equivalent.) Units of apparent power are designated as volt-amperes (abbreviated VA) to differentiate apparent power from either average power or reactive power.
- The power factor is defined as $\cos(\theta_v - \theta_i)$. Since cosine is an even function (the sign of the function is independent of the sign of the argument), the power factor does not indicate whether the voltage is leading or lagging the current. Thus, power factor is said to be either *leading* (if current leads voltage) or *lagging* (if current lags voltage).

It should be emphasized again at this point that the voltage and current are not independent quantities; they are related by the load impedance. For the system of Figure 12.1, for example, the voltage and current phasors are:

$$\underline{V} = Z_L \cdot \underline{I} \qquad \text{Eq. 12.18}$$

where $\underline{V}$ is the voltage phasor across the load, $\underline{I}$ is the current phasor through the load, and Z_L is the load impedance. Thus, the difference between the voltage and current phase angles is simply the phase angle of the load impedance: $\theta_v - \theta_i = \angle\theta_{ZL}$. Therefore, the load impedance sets the power factor. If the load is purely resistive, $\theta_v = \theta_i$, the power factor is one, and the average power is the same as the apparent power. If the load is purely imaginary (as with purely inductive or purely capacitive loads) the power factor is zero and there is no average or real power absorbed by the load.

Section Summary

- *Apparent power* and *power factor* provide an alternate method for characterizing the average power delivered to the load. If the average power is:

  $P = \frac{V_m I_m}{2}\cos(\theta_v - \theta_i)$,

  The apparent power is $\frac{V_m I_m}{2}$ and the power factor is $\cos(\theta_v - \theta_i)$.

12.4 Exercises

1. The current and voltage delivered to a load are $i(t) = 2cos(100t)$ and $v(t) = 120cos(100t+65°)$, respectively. What are the apparent power and power factor of the power delivered to the load?

2. A load consumes 100kW with a power factor pf = 0.85 (lagging). If the load current is 256A (RMS), find the load voltage.

3. An industrial plant has a load which consumes 20kW of power from a $220V_{RMS}$ line. If the power factor is 0.9 (lagging), what is the difference in angle between the load voltage and the load current?

12.5 Complex Power

Apparent power, average power, reactive power, and power factor can all be represented simultaneously in a single parameter called complex power. If we define complex power as:

$$S = \frac{\underline{V}\underline{I}^*}{2} \qquad \text{Eq. 12.19}$$

Where $\underline{V}$ is the phasor representing the voltage, $\underline{I}$ is the phasor representing the current, and the superscript * denotes complex conjugation (simply changing the sign on the imaginary part of the phasor).

Copyright Digilent, Inc. All rights reserved.
Other product and company names mentioned may be trademarks of their respective owners.

If we substitute the magnitude and phase angle representations for the phasors in equation (12.19), we obtain (since complex conjugation simple changes the sign of the phase angle of a complex number):

$$S = \frac{1}{2}(V_m\angle\theta_v)(I_m\angle-\theta_i) = \frac{V_m I_m}{2}\angle(\theta_v - \theta_i) \qquad \text{Eq. 12.20}$$

So that the complex power *S* is a complex number with magnitude $\frac{V_m I_m}{2}$ (or, equivalently, $V_{RMS}I_{RMS}$) and phase angle $\theta_v - \theta_i$. It is easy to see that the magnitude of the complex power is simply the apparent power. If we represent *S* in rectangular coordinates, we obtain:

$$S = P + jQ \qquad \text{Eq. 12.21}$$

Where *P* is the average power,

$$P = \frac{V_m I_m}{2}\cos(\theta_v - \theta_i) = V_{RMS}I_{RMS}\cos(\theta_v - \theta_i)$$

as before, and *Q* is the reactive power,

$$Q = \frac{V_m I_m}{2}\sin(\theta_v - \theta_i) = V_{RMS}I_{RMS}\sin(\theta_v - \theta_i)$$

also as before.

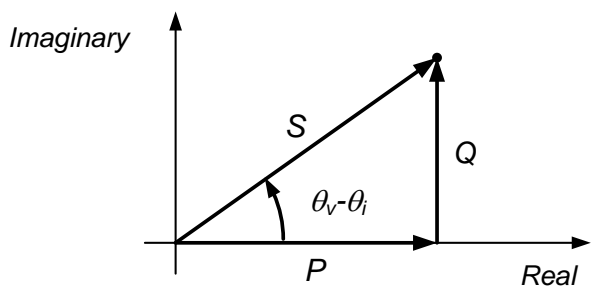

Figure 12.4. Power triangle.

The complex power, real power, reactive power, and apparent power can be represented graphically in the complex plane as a *power triangle,* as shown in Fig. 12.4 below.

One important thing to note about Fig. 12.4 is that this figure differs from a phasor diagram – the components shown on the power triangle are <u>not</u> phasors, since they do not provide magnitude and phase information about sinusoidal signals. The vectors shown in Fig. 12.4 are simply complex numbers.

We conclude this section with an example.

Example 12.1

For the circuit below,

a. find the average power delivered by the source
b. find the power absorbed by the resistor
c. find the apparent, real, and reactive powers delivered by the source
d. sketch a power triangle for the source

Copyright Digilent, Inc. All rights reserved.
Other product and company names mentioned may be trademarks of their respective owners.

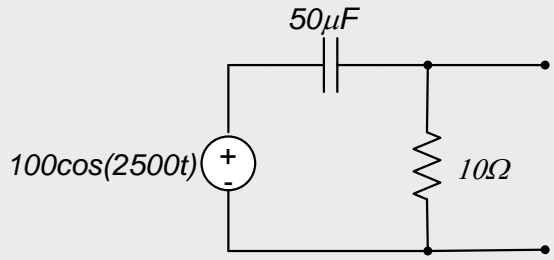

The frequency domain circuit is shown below.

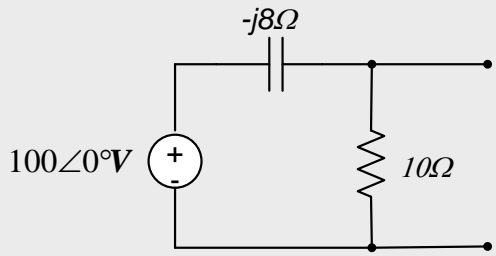

The current delivered by the source is therefore:

$$\underline{I} = \frac{100\angle 0°}{(10 - j8)\Omega} = 7.8\,\angle 38.66° A$$

a. The average power delivered by the source is therefore:

$$P = \frac{(100V)(7.8A)}{2}\cos(0° - 38.66°) = 305W$$

b. The power absorbed by the resistor is the same as the average power delivered by the source, so $P_{10}\Omega = 305W$, which is the same as $R \cdot I_{RMS}^2$.

c. The apparent power is $\frac{(100V)(7.8A)}{2} = 391\ VA$, the reactive power is $Q = \frac{(100V)(7.8A)}{2}\sin(0° - 38.66°) = -244$ VAR, and the real power is simply the average power, $P = 305W$.

d.

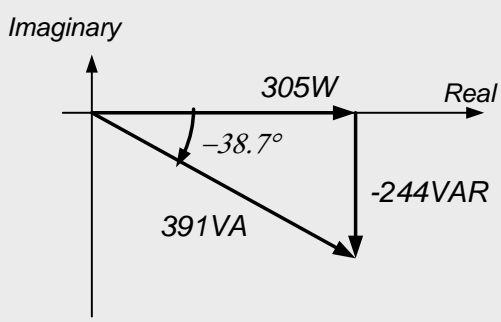

The power triangle is shown below:

Section Summary:

- It is often convenient to express power as a complex number, *S*. This quantity expresses, simultaneously, the average power, the reactive power, the apparent power, and the power factor. Complex power can be determined from the voltage and current phasors as:

  $S = \frac{VI^*}{2}$,

  Where * denotes complex conjugation.

Copyright Digilent, Inc. All rights reserved.
Other product and company names mentioned may be trademarks of their respective owners.

- As with any other complex number, complex power can be expressed in either rectangular or polar coordinates.
    - In rectangular coordinates, the complex power readily provides the real power (P) and reactive power (Q):

      $S = P + jQ$

    - In polar coordinates, the complex power readily provides the apparent power and power factor:

      $S = \frac{V_m I_m}{2} \angle(\theta_v - \theta_i)$

      Where the apparent power is $\frac{V_m I_m}{2}$ and the power factor is given by $\cos(\theta_v - \theta_i)$.

12.5 Exercises

1. The current and voltage delivered to a load are $i(t) = 2\cos(100t - 30°)$ and $v(t) = 120\cos(100t + 65°)$, respectively. What is the complex power delivered to the load?
2.

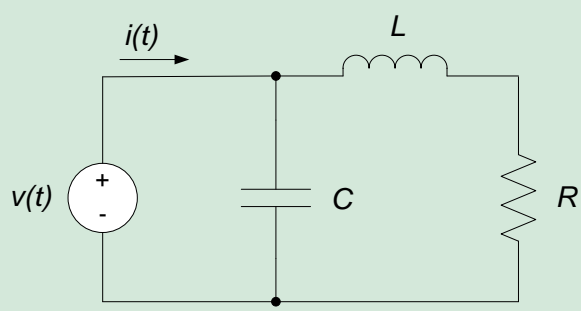

For the circuit shown, $i(t) = 2\cos(100t)$ and $v(t) = 120\cos(100t + 65°)$. Find:
    a. The complex power delivered by the source
    b. The average power delivered by the source
    c. The power dissipated by the resistor

3.

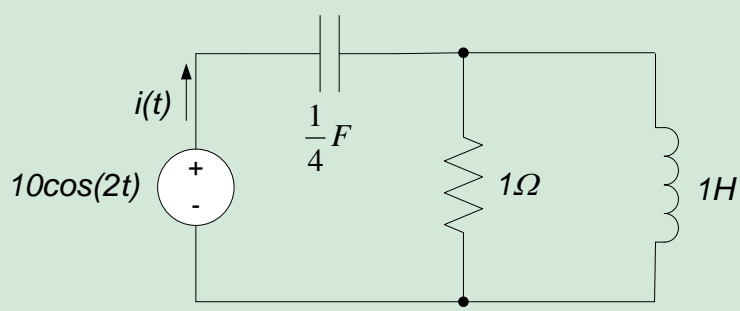

For the circuit shown, find
    a. i(t)
    b. The complex power delivered by the source
    c. The average power delivered by the source

Copyright Digilent, Inc. All rights reserved.
Other product and company names mentioned may be trademarks of their respective owners.

12.6 Power Factor Correction

In previous sections, we saw that power can be considered to be real (average power) or imaginary (reactive power). Reactive power is power which is provided to energy storage elements such as inductors or capacitors; this power is returned to the power source, since inductors and capacitors have no energy dissipation mechanism. The power factor provides a metric for assessing the amount of real power relative to the reactive power delivered to a load. The higher the power factor, the larger the amount of real power relative to reactive power – ideally, a power factor of one means that no reactive power is provided to the load.

Power companies in general cannot charge customers for power which is returned to the power company, so delivering reactive power to a customer is not productive from a power company's standpoint. In fact, since transmission losses will typically result in real power losses due to transmission of reactive power, the power company actually loses power when transmitting reactive power, for which no one pays! Unsurprisingly, this is not popular with power companies.

Large power users, such as factories, may have requirements placed upon them by the power company to provide a minimum power factor for their loads. If the factory cannot meet the required power factor, the power company can refuse to supply power or charge an increased rate for the power they do provide. This chapter illustrates how to re-design an inductive load to increase its power factor.

Most large power users' loads are inductive in nature. Therefore, in this section, we will only consider power factor correction for inductive loads. We illustrate the overall process in the context of an example.

Example 12.2

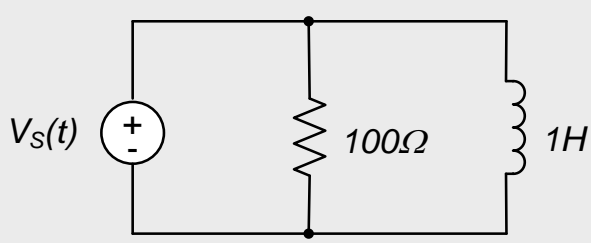

Determine the power factor for the circuit below if $v_s(t)=100\cos(377t)$. Re-design the load so that the power factor is one.

The load in this case consists of a 100Ω resistor in parallel with a 1H inductor. To determine the power factor, we need to determine the current delivered by the source; we do this by determining the equivalent impedance of the load, Z_L:

$$Z_L = \frac{(100\Omega)(j377\Omega)}{100\Omega + j377\Omega} = 96.67°\angle 14.86°$$

Therefore, the current phasor delivered by the source is:

$$\underline{I_s} = \frac{\underline{V_s}}{\underline{Z_L}} = \frac{100\angle 0°}{96.67\angle 14.86°} = 1.03\angle -14.86°$$

The power factor is:

$$pf = \cos(\theta_v - \theta_i) = \cos\big(0° - (-14.86°)\big) = 0.967 \text{ (lagging)}$$

Note that the power factor is lagging, since current lags voltage, this is because the load is inductive in nature.

Copyright Digilent, Inc. All rights reserved.
Other product and company names mentioned may be trademarks of their respective owners.

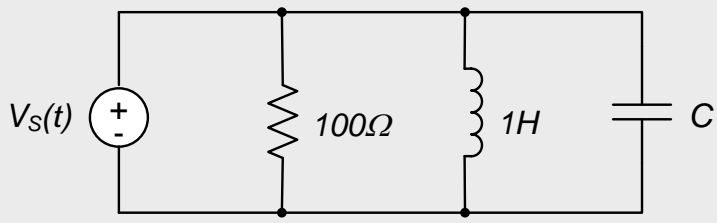

We can change the power factor of the load by adding a capacitor in parallel with the inductive load. The impedance of the capacitor can be used, in essence, to cancel out the inductive impedance of the load. The re-designed circuit is as shown below. The capacitance, C, must be chosen to provide the desired power factor.

In order to determine the necessary size of the capacitor, we first determine the reactive power of the uncompensated system. Without the capacitor, the reactive power is:

$$Q = \frac{V_m I_m}{2}\sin(\theta_v - \theta_i) = \frac{(100V)(1.03A)}{2}\sin(14.86°) = 13.26\ VAR$$

Our goal is to use the capacitor to change this reactive power so that the resulting power factor is as desired, without <u>changing the real power delivered to the load</u>. The capacitor will induce a negative reactive power; in order to achieve a power factor of exactly one, the reactive power introduced by the capacitor must exactly cancel the reactive power of the original load. Thus, the capacitor's reactive power must be:

$$Q_C = -13.26\ VAR$$

For the parallel combination of the resistor, capacitor, and inductor, we can claim:

$$|Q_C| = \frac{V_{RMS}^2}{|Z_C|} = \frac{V_{RMS}^2}{\left|\frac{1}{\omega C}\right|} = \omega C V_{RMS}^2$$

Where $|Q_C|$ is the magnitude of the desired reactive power, and $|Z_C|$ is the magnitude of the capacitor's impedance. Solving the above expression for the desired capacitance provides:

$$C = \frac{|Q_C|}{\omega V_{RMS}^2} = \frac{13.26\ VAR}{(377\ rad/\text{sec})(\frac{100}{\sqrt{2}}V)} = 7\mu F$$

And a $7\mu F$ capacitor placed in parallel with the load will give the desires *pf=1*.

Section Summary:

- A small power factor means that a large portion of the power delivered by the power company to a user is in the form of reactive power. The user does not pay for reactive power, since it is essentially returned to the power company. The power company, however, incurs costs in exchanging reactive power with the user, since <u>transmission</u> of the reactive power results in power dissipation. Power companies, therefore, may require that a user meet a minimum power factor requirement.
- The power factor of an inductive load can be increase. The goal is to increase the power factor without changing the average power delivered to the load.

Copyright Digilent, Inc. All rights reserved.
Other product and company names mentioned may be trademarks of their respective owners.

Real Analog Chapter 12: Lab Projects

12.4.1: Apparent Power and Power Factor

This lab assignment emphasizes the use of apparent power and power factor to quantify the AC power delivered to a load and the power dissipated by the process of transmitting this power.

Initially, our load will be inductive in nature. The power delivered to the load will be transmitted via a resistive network. The apparent power, average power, and power factor associated with the circuit will be measured and related to expectations based on analysis of the circuit. It will be seen that the difference between the apparent power and the average power, as quantified by the power factor, influences the amount of power which is dissipated during power delivery relative to the power provided to the load. We will see that a low power factor corresponds to a situation in which a relatively large amount of power is dissipated in the process of delivering power to a load.

After examining the inductive load, we will modify the load impedance by adding a capacitive component to the load. This will increase the power factor of the load, which will result in more efficient power delivery to the load.

Before beginning this lab, you should be able to:

- Perform frequency-domain analysis of electrical circuits
- Use peak and RMS values to calculate average power
- Calculate power factor from given voltage and current waveforms
- Use peak and RMS values to calculate apparent power

After completing this lab, you should be able to:

- Measure the power factor and apparent power delivered to a load by an AC source
- State the effect of power factor on the power dissipation due to transmitting power to a load

This lab exercise requires:

- Analog Discovery 2 module
- Digilent Analog Parts Kit
- Digital multimeter (optional)

Symbol Key:

DEMO — Demonstrate circuit operation to teaching assistant; teaching assistant should initial lab notebook and grade sheet, indicating that circuit operation is acceptable.

ANALYSIS — Analysis; include principle results of analysis in laboratory report.

SIM — Numerical simulation (using PSPICE or MATLAB as indicated); include results of MATLAB numerical analysis and/or simulation in laboratory report.

DATA — Record data in your lab notebook.

General Discussion:

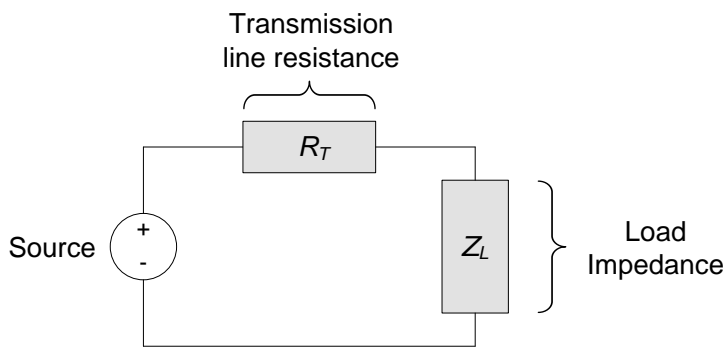

Figure 1. Power delivery system block diagram.

A typical power delivery system is shown in Fig. 1. The source provides power to some load via a transmission line. The transmission line typically has some resistance, R_T. The process of delivering power to the load results in undesirable power losses due to the transmission line resistance. One primary goal of power delivery is to provide the necessary average power to a load with a minimum of power lost during the process of the power delivery. Unfortunately, the reactive power (which is not useful to the load) causes power losses during transmission. Thus,

Copyright Digilent, Inc. All rights reserved.
Other product and company names mentioned may be trademarks of their respective owners.

it is desirable to minimize the reactive power delivered to the load in order to reduce the average power dissipated during transmission, relative to the average power delivered to the load. The apparent power and the power factor make it relatively easy to quantify these effects.

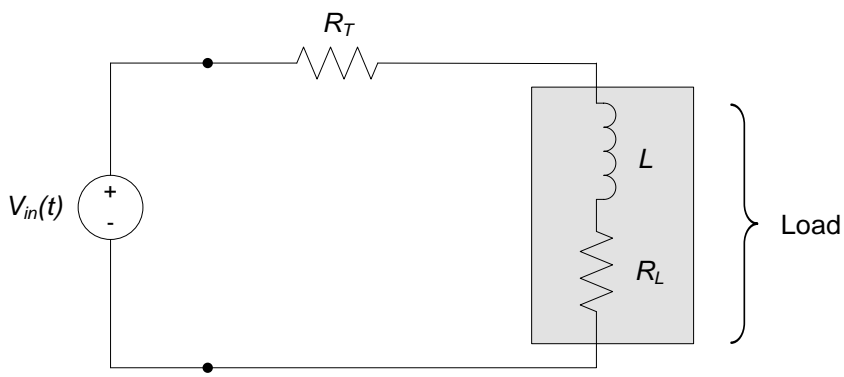

Figure 2. Circuit used to implement the system of Figure 1.

In this lab assignment, we will emulate the system of Fig. 1 with the circuit shown in Fig. 2. The load is composed of a series combination of an inductor, L, and a load resistance, R_L. The "transmission line" resistance is represented by the resistor R_T. In this lab assignment, we will examine the effects of the load's power factor on the power dissipated by the resistor R_T. For the purposes of this lab assignment, we will emphasize the transmission line effects by making the resistance R_T large relative to the load impedance.

Pre-lab:

Nominal values for the parameters in the circuit of Fig. 2 are:

- $V_{in}(t) = 1\cos(2\pi \cdot 5000t)$ (e.g. the input sinusoid has a $1V_{0\text{-}P}$ amplitude and a 5kHz frequency.)
- L = 1mH
- $R_T = 10\Omega$
- $R_L = 10\Omega$, 47Ω, and 100Ω.

ANALYSIS

Analyze the circuit of Fig. 2 to determine, <u>for each value of R_L</u>[1],

a. the RMS current delivered by the source,
b. the RMS load voltage,

[1] The calculations are simple, but rather tedious. The MATLAB m-file associated with this lab can be used to streamline these calculations. Run the m-file and input the appropriate resistance values when prompted. Assume that the inductor resistance is zero for the pre-lab calculations.

Copyright Digilent, Inc. All rights reserved.
Other product and company names mentioned may be trademarks of their respective owners.

c. the average power delivered to the load,
d. the apparent power delivered to the load,
e. the load's power factor,
f. the average power dissipated by the resistor R_T[2], and
g. the ratio between the average power dissipated by the resistor R_T and the average power delivered to the load.

Create a table providing the above parameters for each load resistance value.

Lab Procedures:

a. Construct the circuit of Fig. 2 using the 10Ω load resistance and the other component values as given in the pre-lab.

DATA

i. Be sure to measure and record actual resistance values of the components, including the inductor resistance.

ii. Use one channel of your arbitrary waveform generator to apply the sinusoidal input voltage provided in the pre-lab. Do not turn on the waveform generator yet.

iii. Use channel 1 (CH1) of your oscilloscope to measure the input voltage and channel 2 (CH2) of your oscilloscope to measure the voltage across the load. Set up a math channel as follows:
- Channel M1: the current through the load. This can be calculated from the voltage difference across the resistor R_T, divided by the resistance R_T.

iv. Create measurements using the "Measure" button to display:
- The RMS value of the load current (channel M1)
- The RMS value of the load voltage (CH2)

b. Turn on the waveform generator to apply power to your circuit.

DATA

i. Record an image of the oscilloscope window, showing the three waveforms and two measurements listed in part a above. Record the following measurements in your lab notebook:
- The RMS value of the load voltage
- The RMS value of the load current
- The phase difference between the load voltage and the load current

ii. Repeat the measurements of part b, for the other two load resistors provided in the pre-lab. (R_L = 47Ω and 100Ω.)

iii.

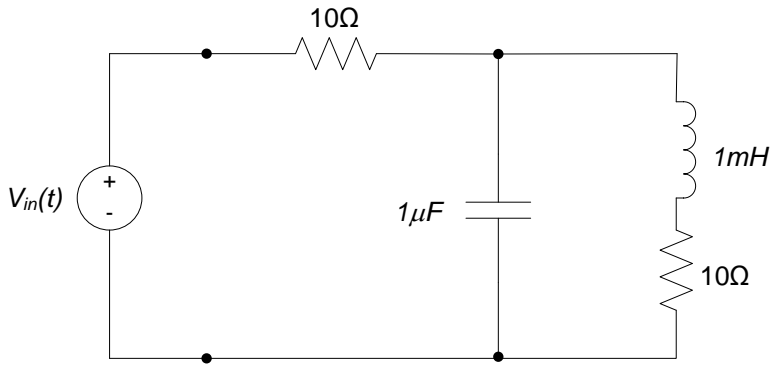

Figure 3. Circuit with capacitor in parallel with load.

Replace the 10Ω load resistor in the circuit. Modify the load to include a 1μF capacitor in parallel with the previous load, as shown in Fig. 3 below. Repeat the measurements of part b above.

DEMO

iv. Demonstrate operation of your circuit to the TA and have them initial the appropriate page(s) of your lab notebook and the lab worksheet.

[2] The power dissipated by the transmission line resistance can be determined from $P = R \cdot I_{RMS}^2$.

Copyright Digilent, Inc. All rights reserved.
Other product and company names mentioned may be trademarks of their respective owners.

Post-lab Exercises:

1. Re-run the pre-lab calculations using your measured values of R_T, R_L, and inductor resistance, for each value of load resistance.

ANALYSIS

2. Use the measurements you made in the lab procedures to calculate the following parameters, for each value of load resistance in parts a through c of the lab procedures:
   a. The power factor of the load
   b. The apparent power delivered to the load, as determined from the RMS load voltage and the RMS load current: $|S| = V_{RMS} I_{RMS}$
   c. The average power delivered to the load, as determined from the RMS load voltage, the RMS load current, and the power factor: $P_L = V_{RMS} I_{RMS} \cos(\theta_v - \theta_i)$.
   d. The power dissipated by the transmission line resistor R_T: $P_T = R_T \cdot I_{RMS}^2$.
   e. The ratio between the average power dissipated by the transmission resistor and the average power delivered to the load, $\frac{P_T}{P_L}$.

ANALYSIS

Also perform the above calculations for the circuit of part d of the lab procedures. (e.g., the circuit with the capacitor in parallel with the load.)

Copyright Digilent, Inc. All rights reserved.
Other product and company names mentioned may be trademarks of their respective owners.

Real Analog Chapter 12: Homework

12.

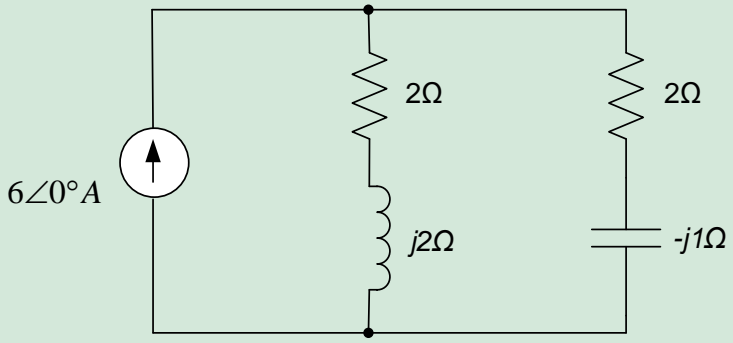

1 The circuit shown is described in the frequency domain. Determine the average power absorbed or generated by each circuit element.

12.

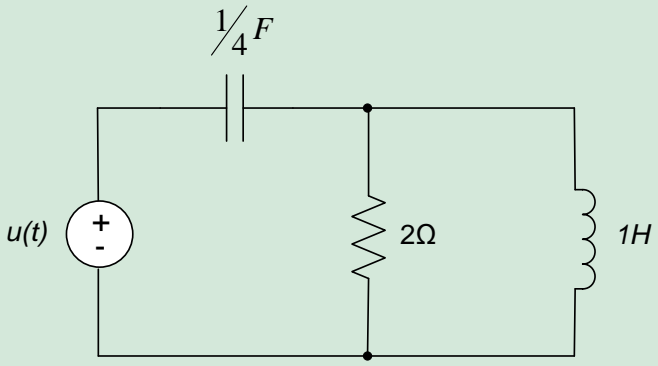

2 Find the average power generated by the source in the circuit below, if *u(t) = 10cos(2t)*.

12.3 For the circuit of problem 2, find the power absorbed by the resistor.

12.

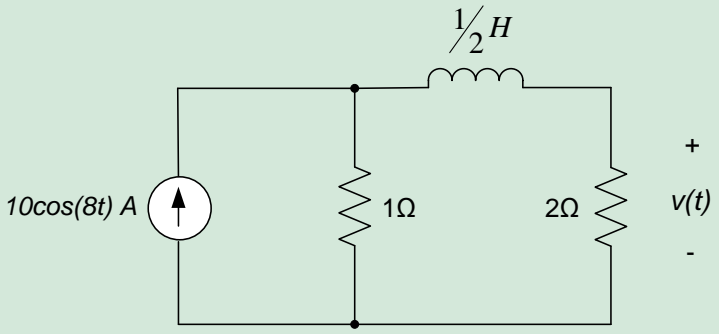

4 For the circuit below, find:

a. The voltage *v(t)*
b. The average power delivered by the source.
c. The complex power delivered by the source
d. The inductor power

12.5 A load consumes 150kW with a power factor pf = 0.7 (lagging). If the load current is 240A (RMS), find the load voltage.

Copyright Digilent, Inc. All rights reserved.
Other product and company names mentioned may be trademarks of their respective owners.

12.6 An industrial plant has an inductive load which consumes 10kW of power from a 220VRMS line. If the power factor is 0.8, what is the difference in angle between the load voltage and the load current?

12.

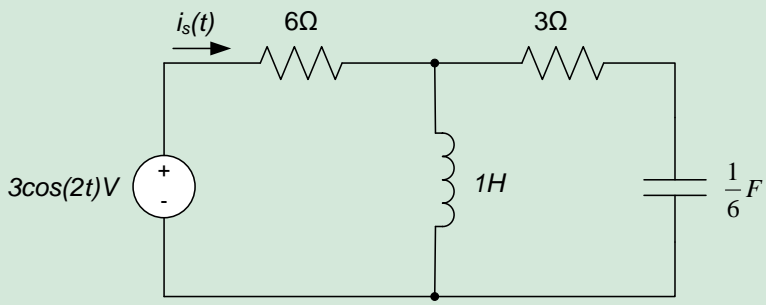

7 For the circuit below,

a. Find the complex power delivered by the source.
b. Sketch a power triangle for the power delivered by source.
c. Find the average power delivered by the source.
d. Find the total power absorbed by both resistors.
e. Find the power absorbed by the 3Ω resistor.

12.

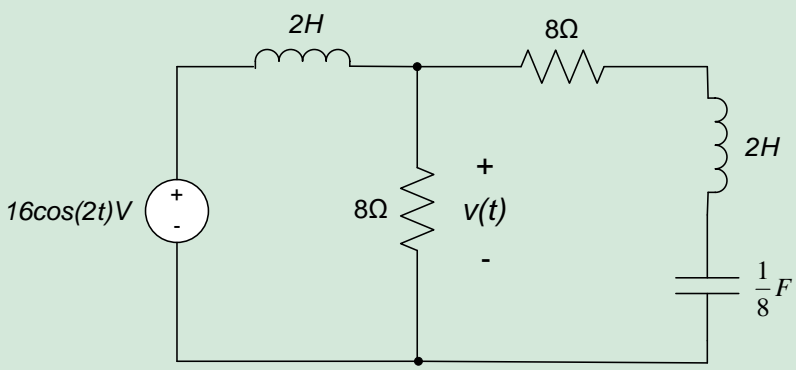

8 For the circuit shown, find:

a. v(t), t→∞
b. The complex power delivered by the source.
c. The average power delivered by the source.
d. The reactive power delivered by the source.

12.9 For the circuit shown, $v(t) = 120\cos(100t + 65°)\,V$ and $i(t) = 2\cos(100t + 30°)\,A$

a. The complex power delivered by the source.
b. The power dissipated by the resistor.
c. The equivalent impedance seen by the source.

Copyright Digilent, Inc. All rights reserved.
Other product and company names mentioned may be trademarks of their respective owners.

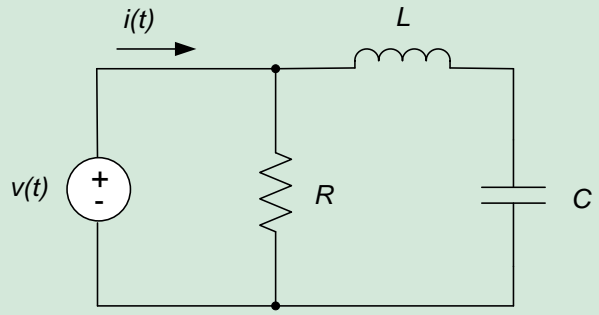

12.

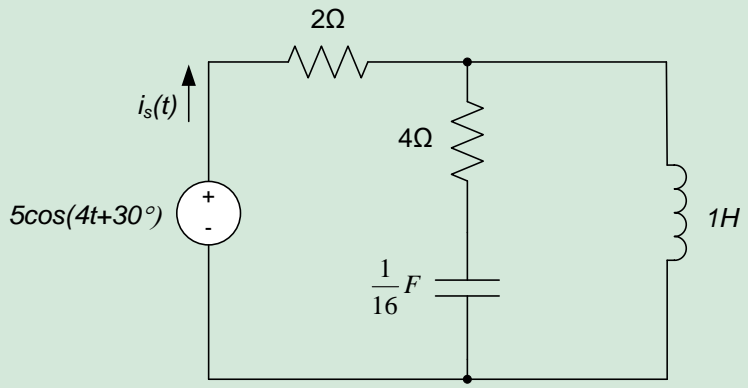

10 For the circuit shown, find:

a. The equivalent impedance seen by the source.
b. The complex power delivered by the source.

12.

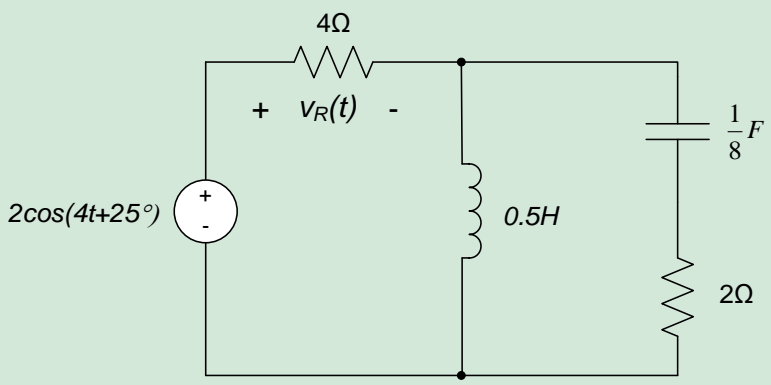

11 For the circuit shown,

a. Find the complex power delivered by the source.
b. Sketch a power triangle for the power delivered by the source.

Copyright Digilent, Inc. All rights reserved.
Other product and company names mentioned may be trademarks of their respective owners.